Date

Names

Location: _____

Moraine landscape

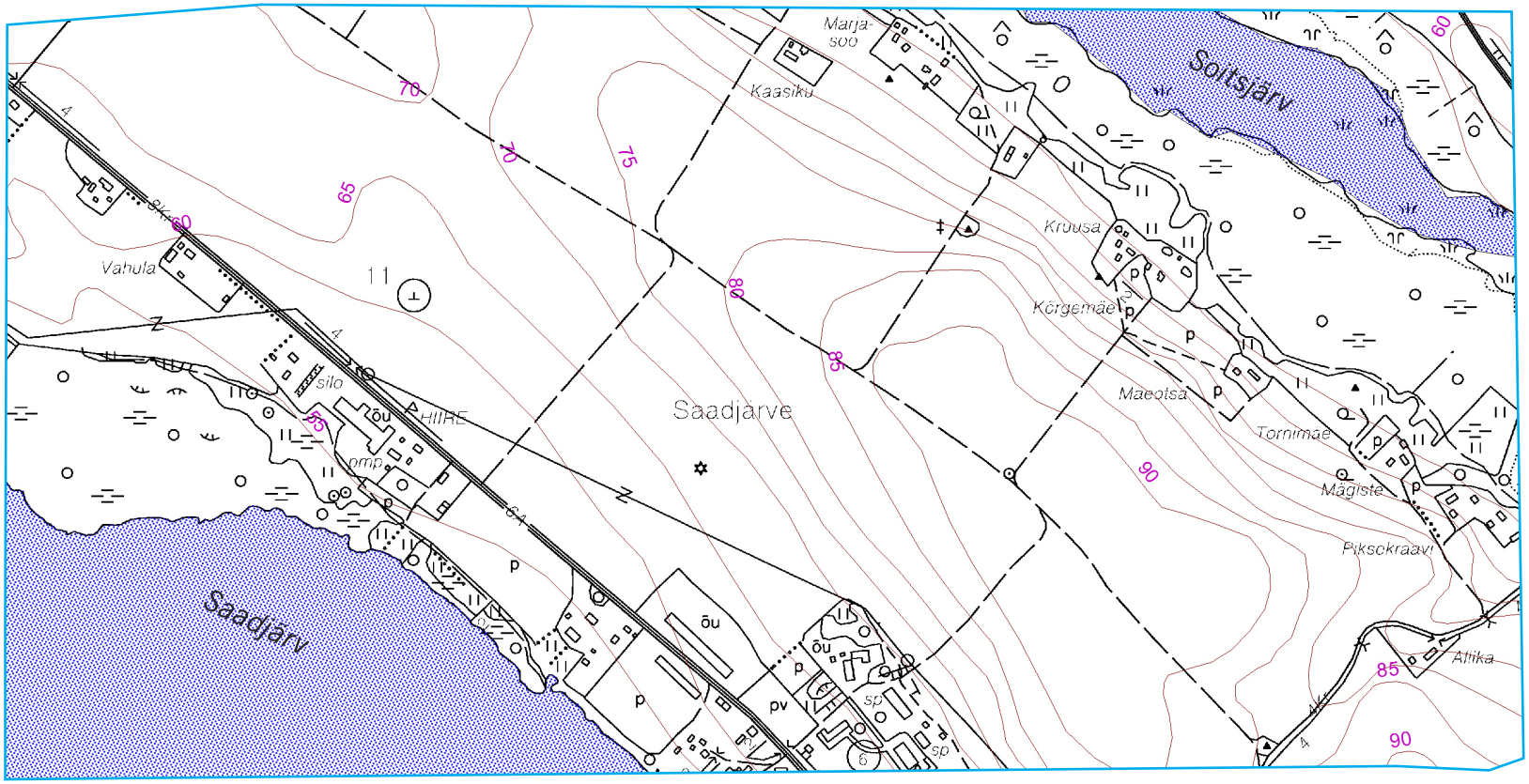

The buildings on the map cannot be seen from the observation point. Why? Explain based on the information provided on the map.

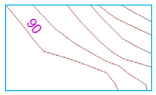

Answer the following questions with the help of isohypses*.

*

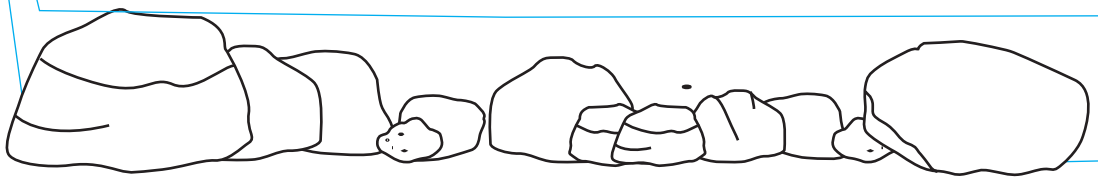

The absolute height or height above sea level of the moraine of Lake Saadjärv.

The height of our location from the shoreline of Lake Saadjärv.

Supported by The foundation Environmental Investment Centre

Let us study gravel.

Which rocks did we find from the sample?

Where are the rocks from?
How did the rocks get here?

Draw up an estimated pie chart, which shows how much of the following can be seen from the viewing platform:

- ☐ open landscape
- ☐ coniferous forest
- ☐ deciduous forest
- ☐ waterbodies
- ☐ _____

graphical symbols*

*Use any graphical symbols you like

Write down 1–3 keywords to describe what the view looked/will look like:

12,000 years ago	6,000 years ago	3,000 years ago	100 years ago	100 years from now

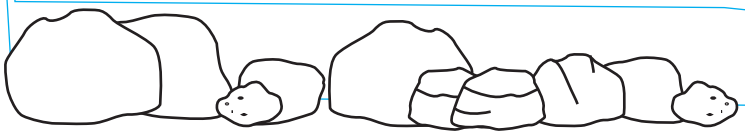

The most memorable experience in the viewing platform:

Supported by The foundation Environmental Investment Centre